SCHEDA 5

COMPLETA LE CATENE SAPENDO CHE:

△ = -4 ○ = -1

20 → △ → ○ → ○ → △ → △ = ...

17 → ○ → ○ → △ → △ → ○ = ...

18 → △ → △ → △ → ○ → ○ = ...

15 → ○ → △ → △ → ○ → △ = ...

16 → ○ → △ → ○ → △ → ○ = ...

12 → ○ → △ → △ → △ → ○ = ...

19 → ○ → △ → △ → ○ → ○ = ...